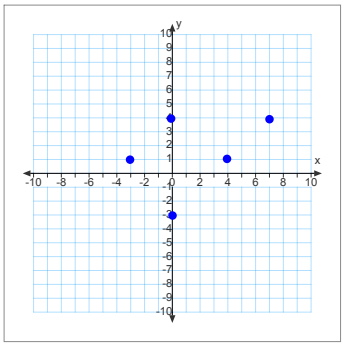

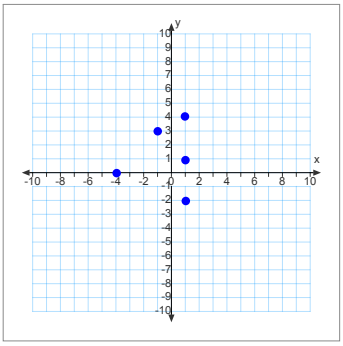

Express the relation shown as a table.

Dec 16-9:38 AM

Express the relation shown as a set of ordered pairs.

Dec 16-9:43 AM

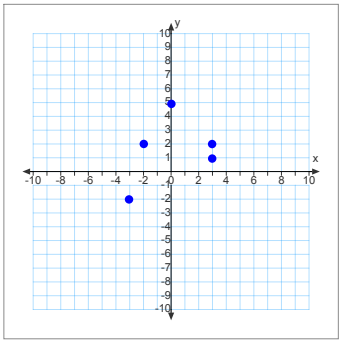

Express the relation shown by mapping.

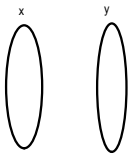

Dec 16-9:43 AM

Graph the following relation

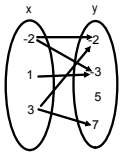

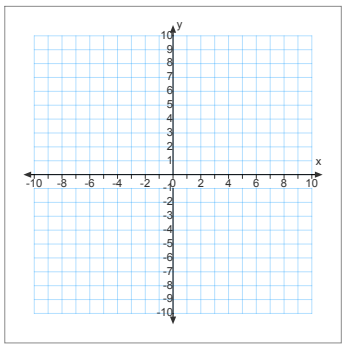

Dec 16-9:45 AM

List the ordered pairs, then Graph the following relation

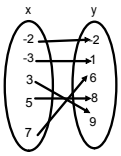

(,)

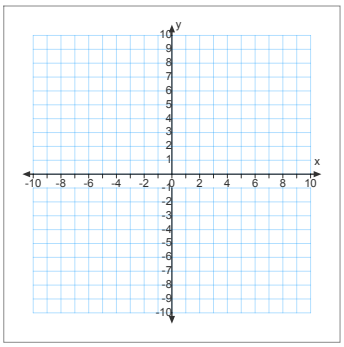

Dec 16-9:50 AM

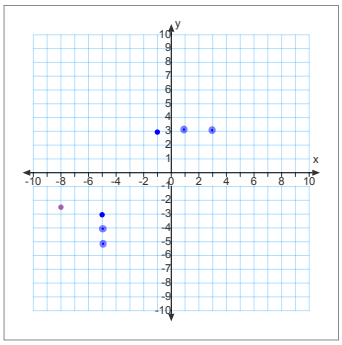

Express the relation shown to the right by:
a) mapping
b) ordered pairs
c) x-y table
d) stating the inverse of the relation in ordered pairs form

Dec 16-9:55 AM